Activity Sheet: KS2

COUNTING IN MULTIPLES

Q1) If there are four eggs in each nest, how many eggs will there be in total?

01

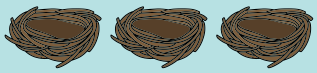

3 NESTS

02

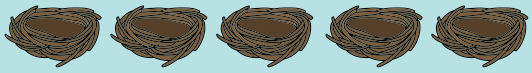

5 NESTS

03

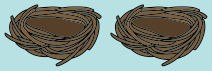

2 NESTS

04

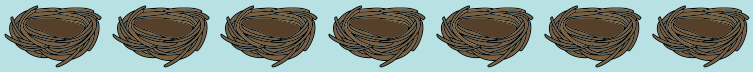

7 NESTS

05

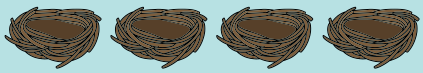

4 NESTS

Q2) If there are three eggs in each nest, how many eggs will there be in total?

01

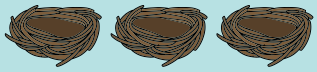

3 NESTS

02

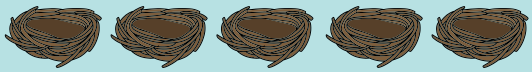

5 NESTS

03

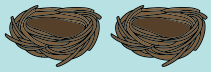

2 NESTS

04

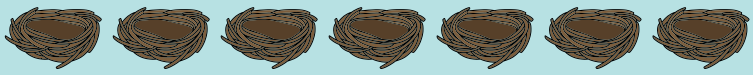

7 NESTS

05

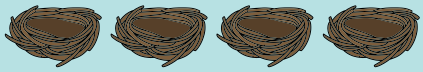

4 NESTS

Q3) Each year Polly the peregrine lays three eggs in her nest.
Count in two's to find out how many eggs she'll have after nine years.
You can draw the number of eggs in nests below to help you.

Draw out the nest in the box below to help

Q4) If there are two eggs in each nest, how many eggs will there be in total?

01 3 NESTS

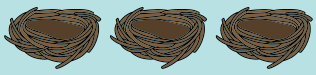

02 5 NESTS

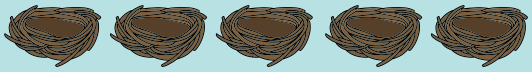

03 2 NESTS

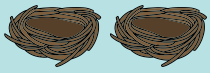

04 7 NESTS

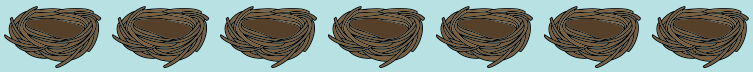

05 4 NESTS

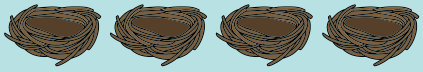